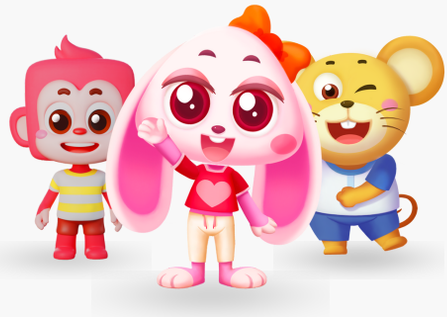

Spark Math

Independence Day Math
Lower Elementary

Scan for your FREE trial class

1

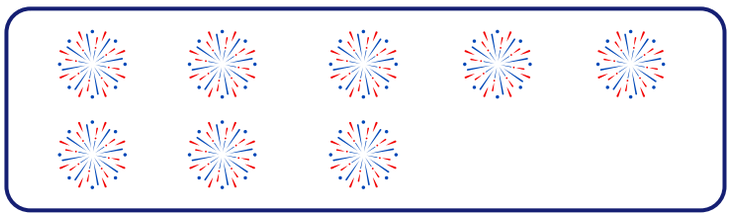

Count and circle the correct answer.

6 7 8

2

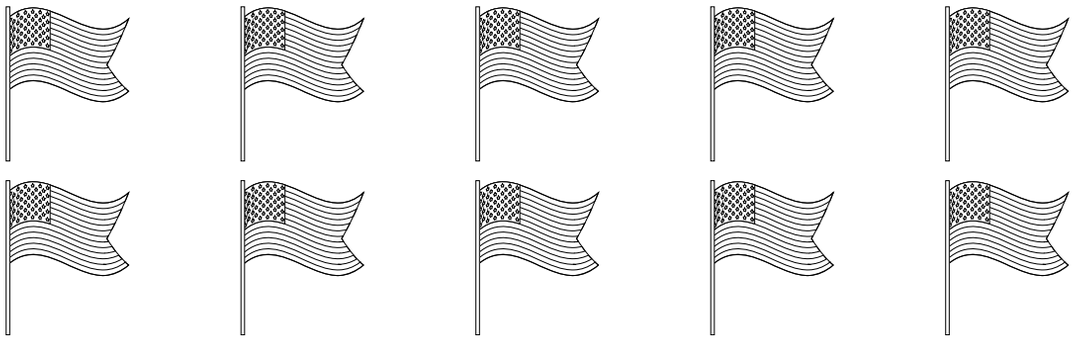

Color the correct number of flags.

Six

3

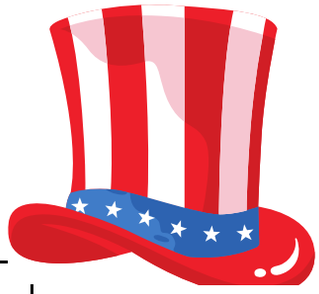

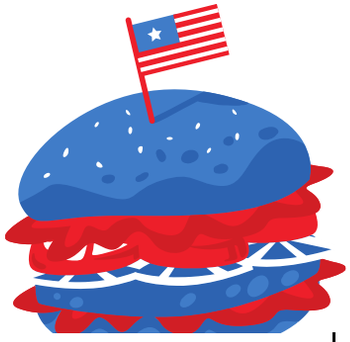

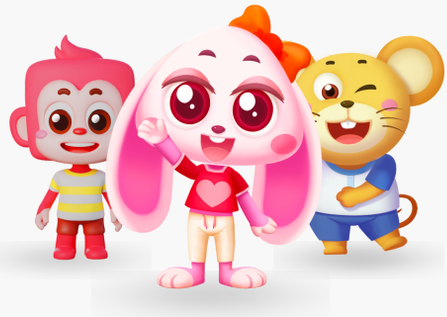

Draw a line from the number to the correct group of objects and color the stars red, white, and blue.

6 Six

7 Seven

9 Nine

8 Eight

4 Four

Spark Math

Independence Day Math
Lower Elementary

Scan for your FREE trial class

4

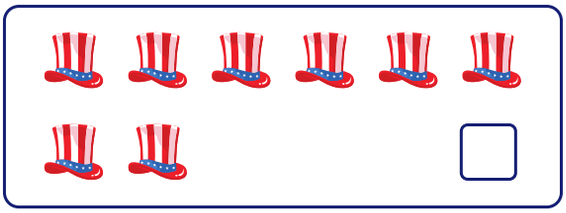

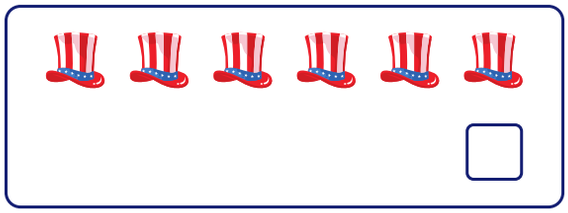

Count and compare.

☐ Is greater than ☐

5 Benny and Lisa picked 9 flags in two different ways.

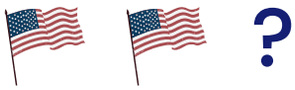

Benny

2 and ☐ make 9

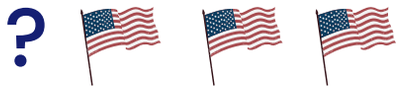

Lisa

☐ and 3 make 9

6

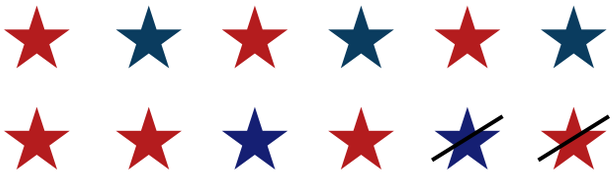

Which one of the following number sentences best describes the picture below?

(1) 10-2 (3) 12-10

(2) 12-2 (4) 14-4

7 Fill in each blank with the correct answer.

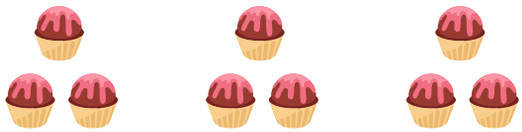

3 + 3 + 3 = _____ 3 threes = _____

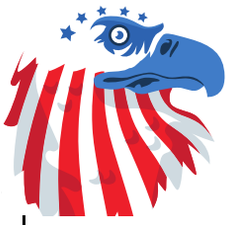

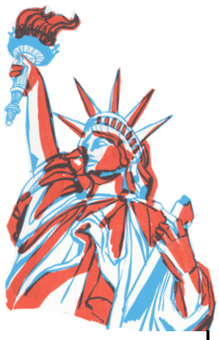

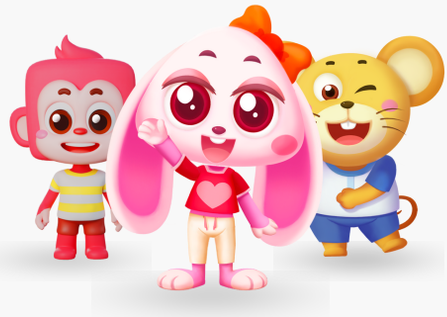

Spark Math

Independence Day Math
Lower Elementary

Scan for your FREE trial class

8

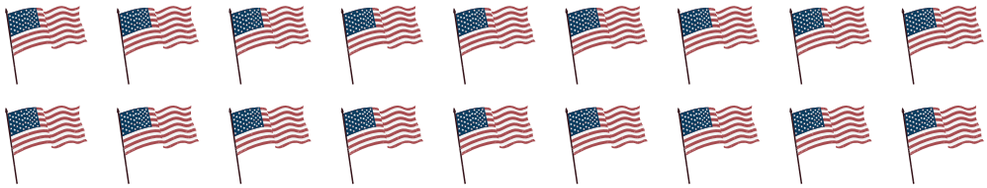

Put 18 flags equally into 3 groups.

There are _____ flags in each group

9

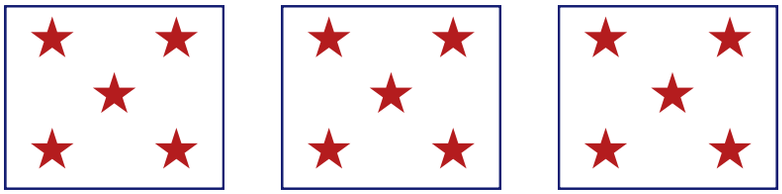

Study the diagram below. Which equation below best describes the diagram above?

(1) 3 x 5 (2) 5+3 (3) 5 ÷ 3 (4) 3-5

10

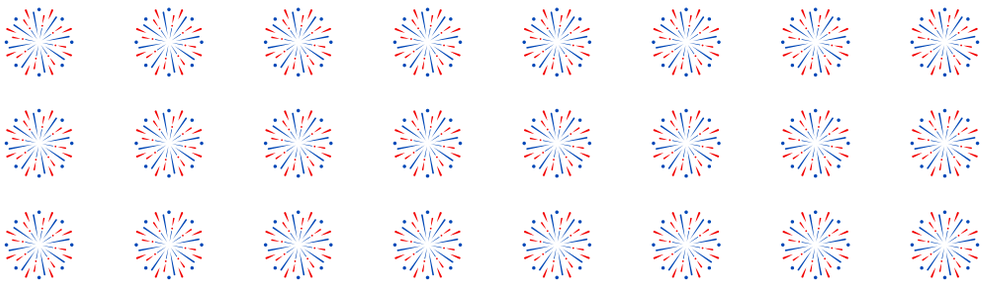

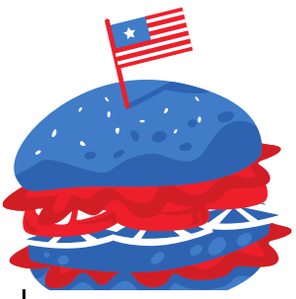

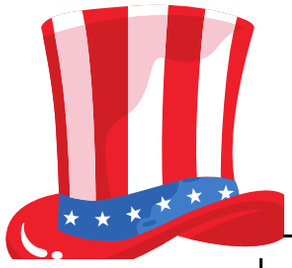

Circle 8 groups of 3 fireworks.